Lukumäärä-numeromerkki 6–10 B

1. Kuinka monta palloa on ruudukossa?

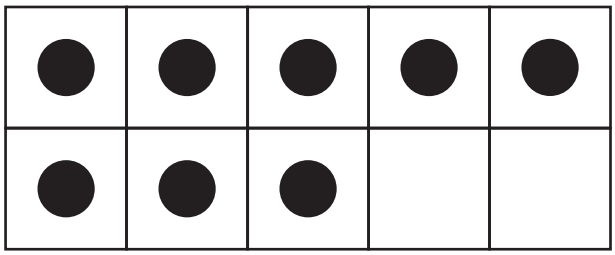

● _____

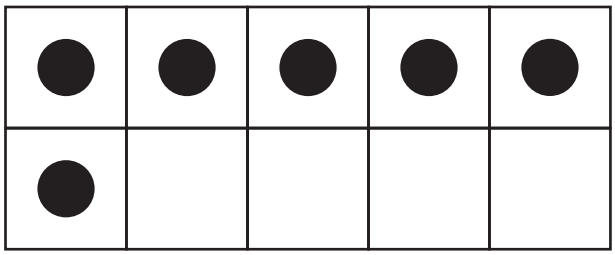

● _____

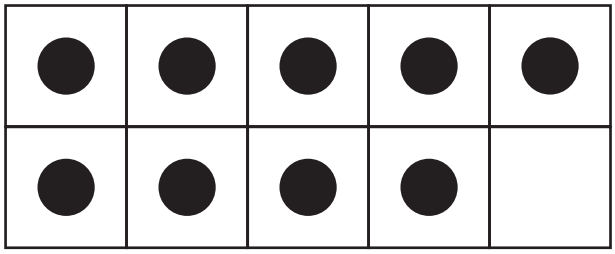

● _____

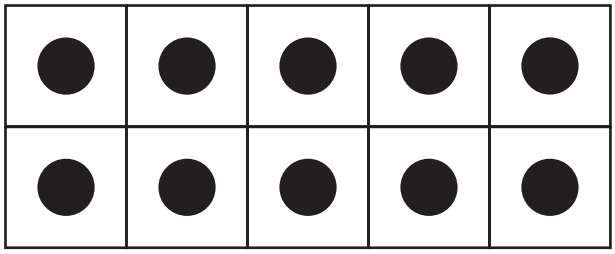

● _____

2.

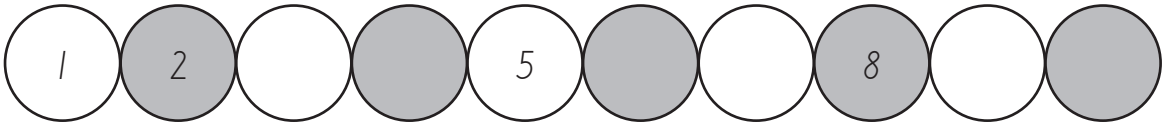

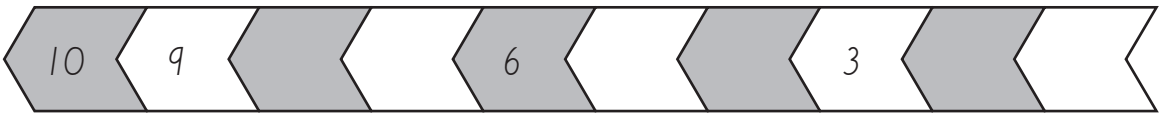

Merkitse puuttuvat numerot lukujonoon.

© ThinkMath 2014