Quantities and numbers A

1. How many?

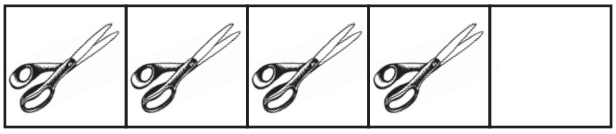

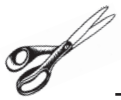

_____

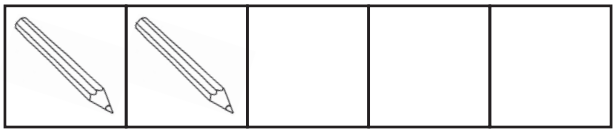

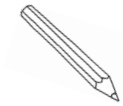

_____

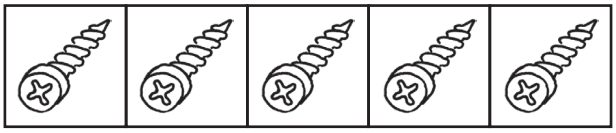

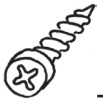

_____

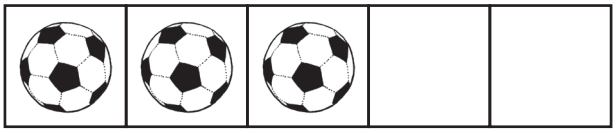

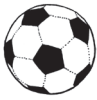

_____

2.

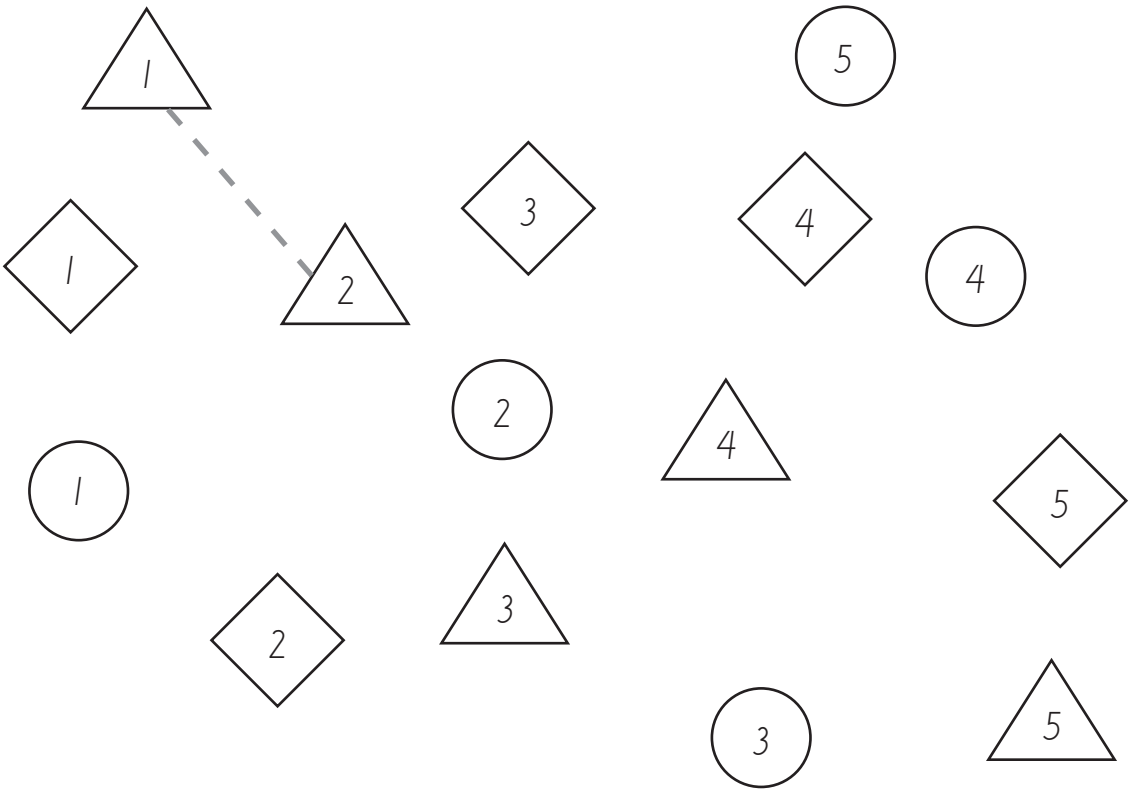

Connect the similar type of shapes in numerical order.

© ThinkMath 2014