Quantities and numbers B

1. How many?

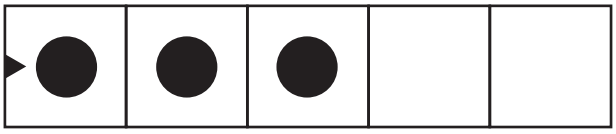

● _____

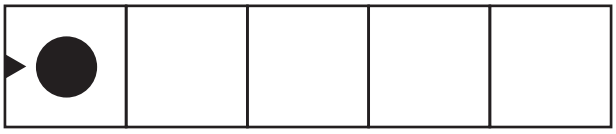

● _____

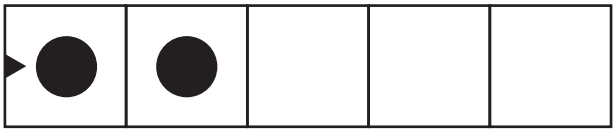

● _____

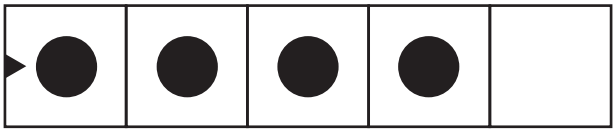

● _____

2. Draw as many dots as the number indicates.

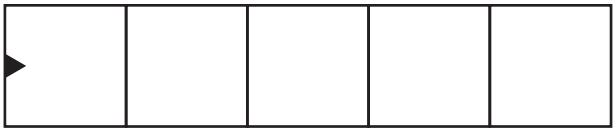

4

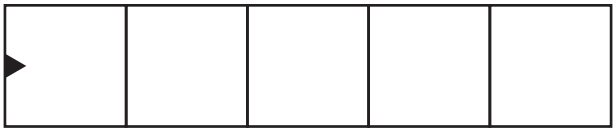

3

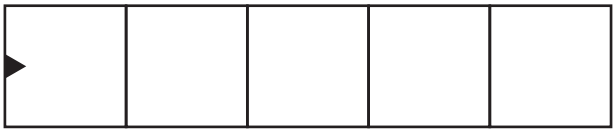

5

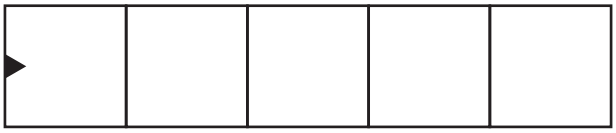

2

3.

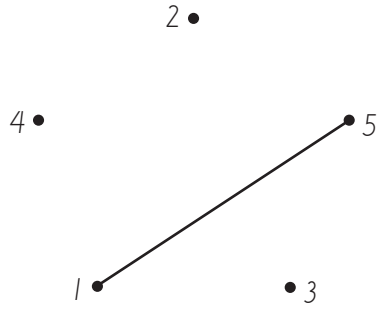

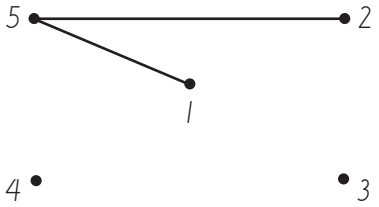

Connect the dots in numerical order.

© ThinkMath 2014